סכום 5

צבעו את הבלונים בשני צבעים שונים כך שהצביעה תתאים לתרגיל החיבור. כתבו את הסכום.

דוגמה:

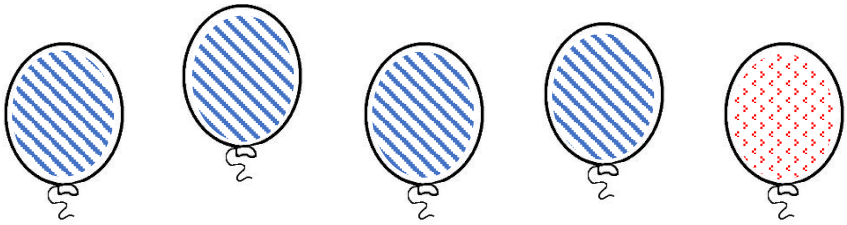

4 + 1 = 5

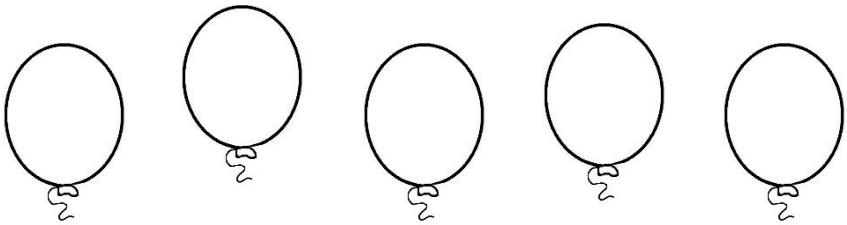

3 + 2 = ☐

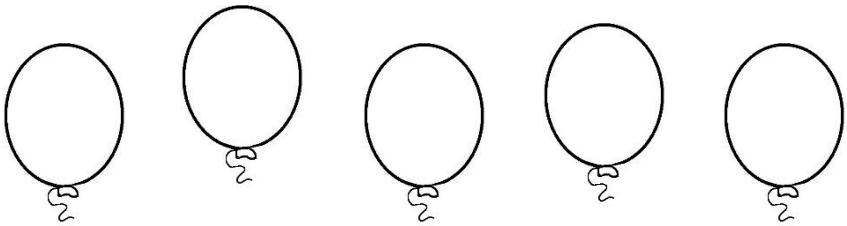

5 + 0 = ☐

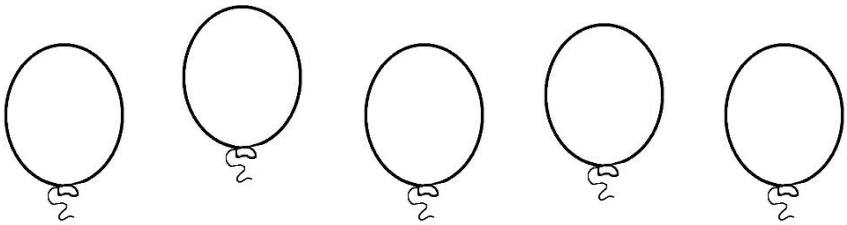

1 + 4 = ☐

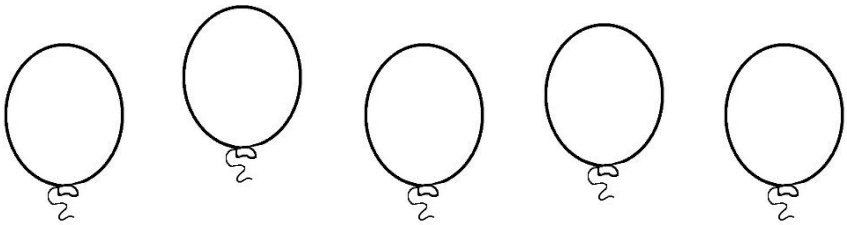

2 + 3 = ☐

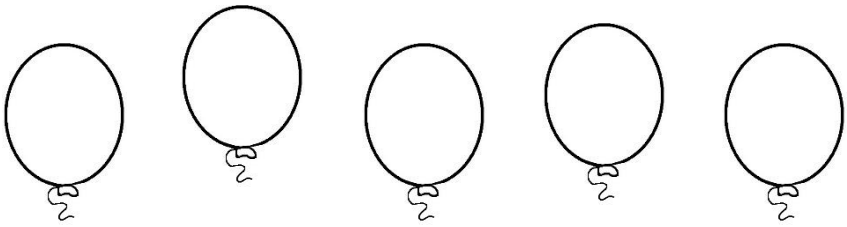

4 + 1 = ☐

© כל הזכויות שמורות – אתר "עפיפונים" https://afifonim.co.il